Investigating stability

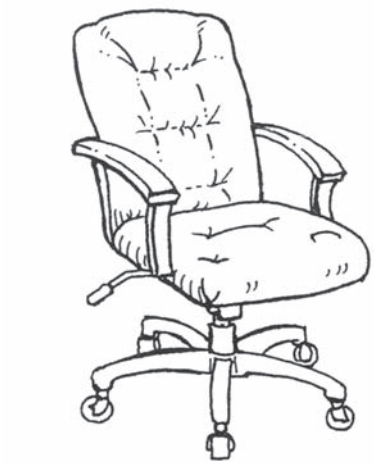

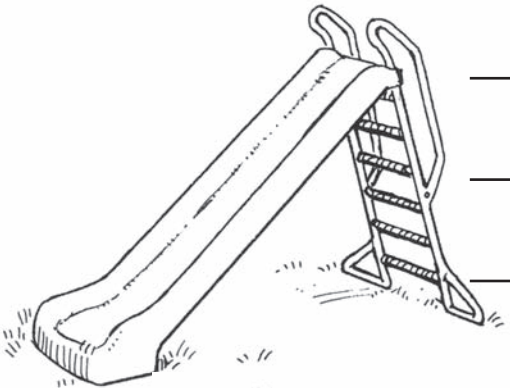

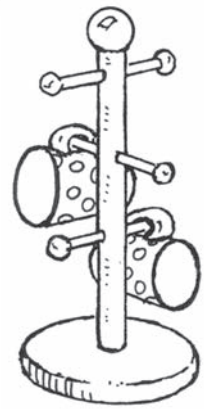

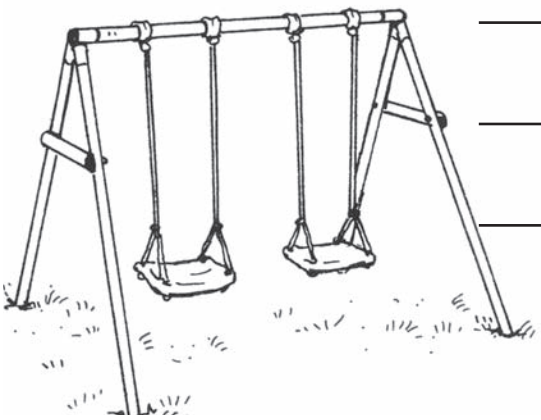

- Label the part which makes each structure stable.
- Explain why it is important that each object is stable.

Illustration © Jane Bottomley

SCHOLASTIC PHOTOCOPIABLE