Name: _____ Date: _____

Circuits and bulbs

- Set up each circuit as shown below. Write a sentence under each picture to describe what happens in the circuit. Try to compare it with other circuits.
- Can you see any pattern in the results? Can you explain this pattern? Write your answer on the back of this sheet.

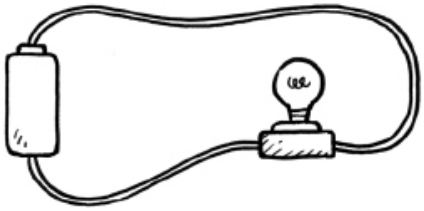

1. One battery and one bulb

_____

_____

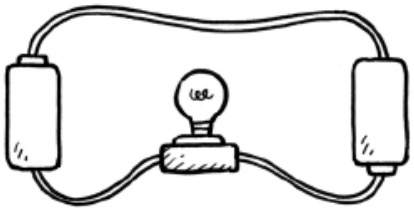

2. Two batteries and one bulb

_____

_____

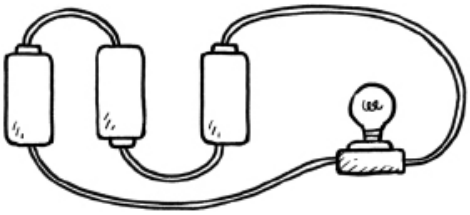

3. Three batteries and one bulb

_____

_____

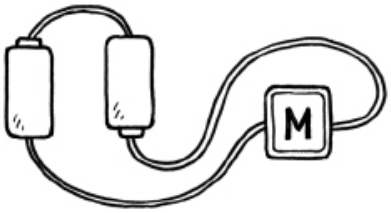

4. Two batteries and one motor

_____

_____

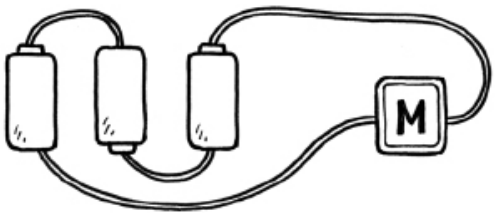

5. Three batteries and one motor

_____

_____

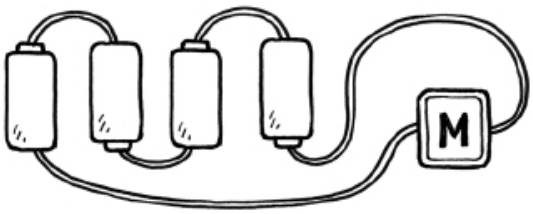

6. Four batteries and one motor

_____

_____

I can make circuits containing different numbers of components and explain what happens.

How did you do?

PHOTOCOPIABLE

SCHOLASTIC
www.scholastic.co.uk